Skolplus.se

Matte+

Träna mera

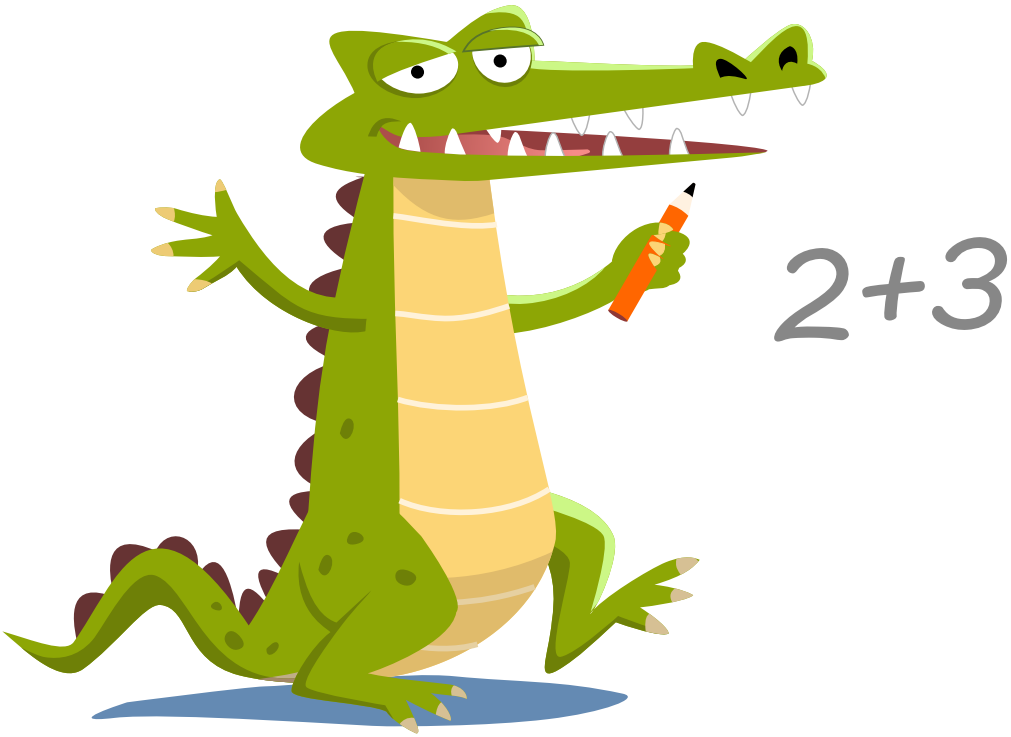

Addition 0-5

Talkamrater till talen 2-5
Lika och inte lika
Addition

Namn: .....

Upphovsrätten till materialet tillhör Skolplus AB och respektive upphovsman. Materialet kan användas i den egna interna verksamheten under förutsättning att man har en licens för Skolplus. Se vår webbsida skolplus.se för priser. Materialet får ej spridas vidare på till exempel internet.

Av Sara Bergroth och Skolplus AB

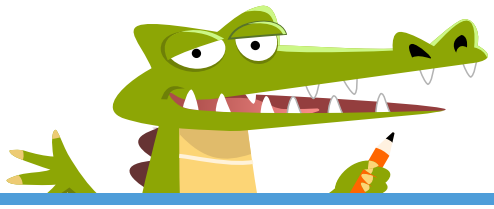

Det finns 2 bananer. Hur många är under locket? Skriv additionen.

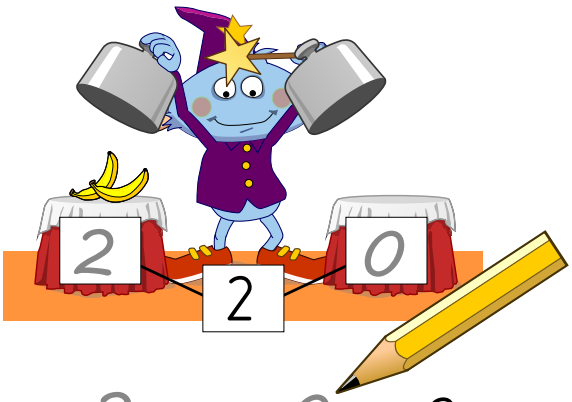

2 + 0 = 2

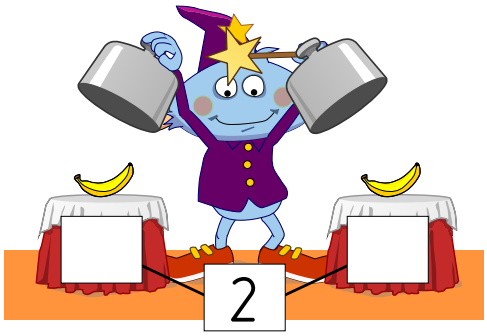

_____ + _____ = 2

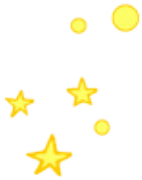

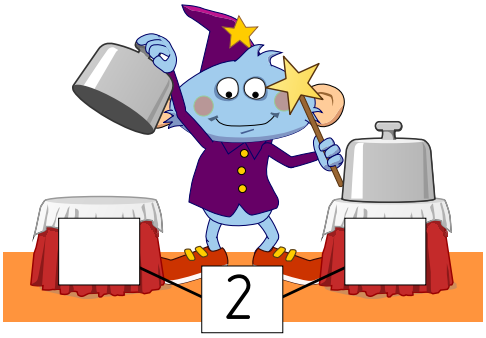

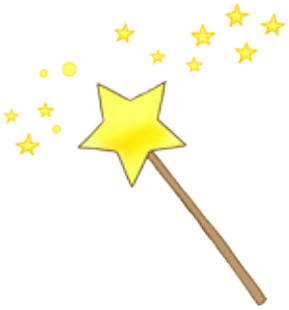

_____ + _____ = 2

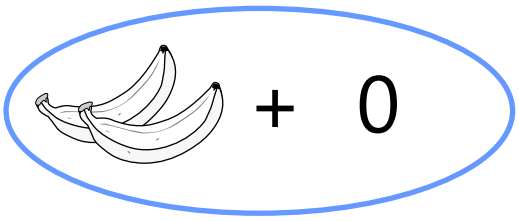

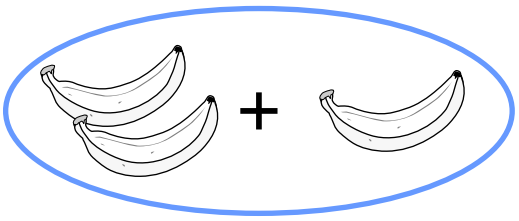

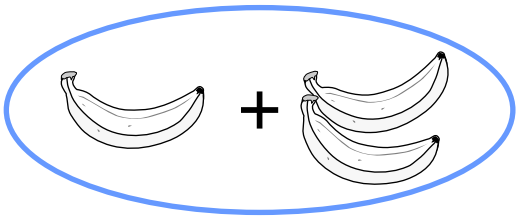

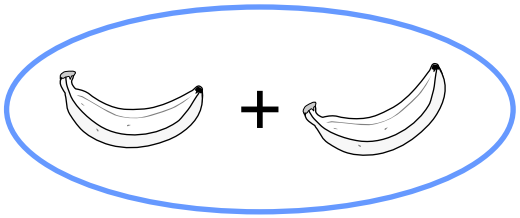

Måla där summan är 2.

©Sara Bergroth och Skolplus AB. Användande av detta upphovsrättsskyddade material kräver giltig licens för Skolplus.

Det finns 3 möss. Hur många har gömt sig i mushålet? Skriv additionen.

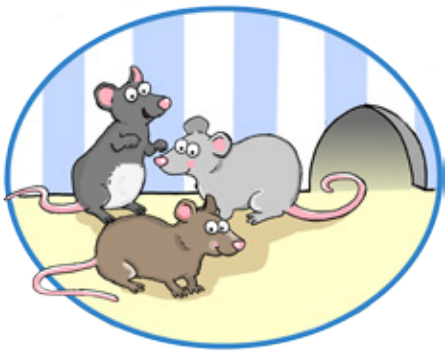

3 + 0 = 3

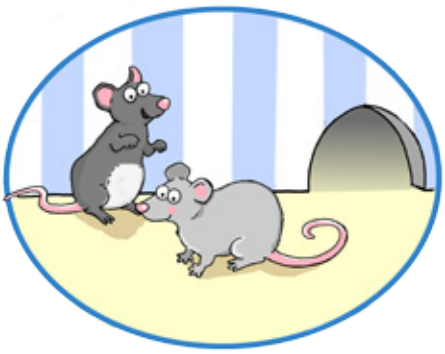

_____ + _____ = 3

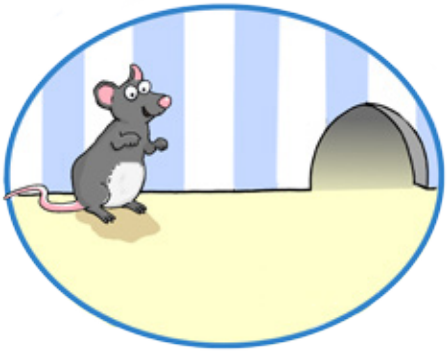

_____ + _____ = 3

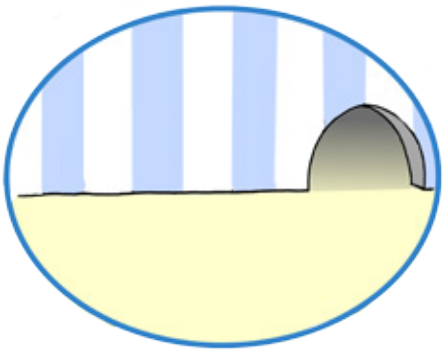

_____ + _____ = 3

Dra streck mellan talen som tillsammans är 3.

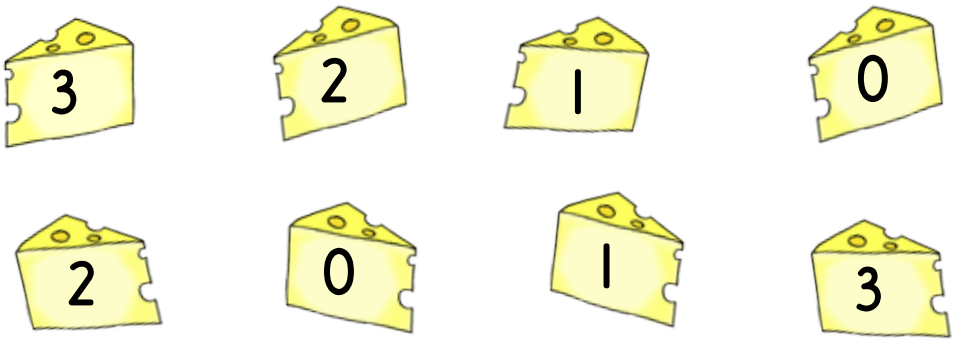

©Sara Bergroth och Skolplus AB. Användande av detta upphovsrättsskyddade material kräver giltig licens för Skolplus.

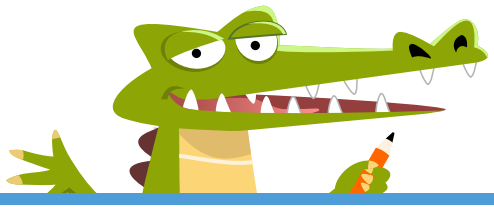

Det finns 4 äpplen. Hur många är under locket? Skriv additionen.

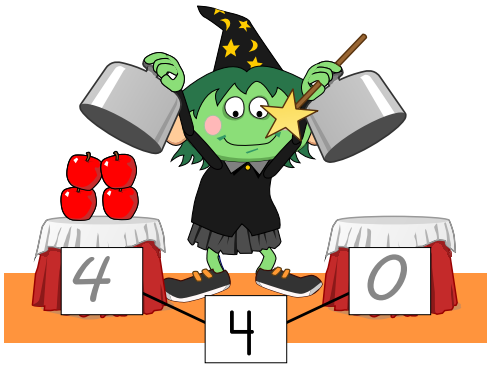

4 + 0 = 4

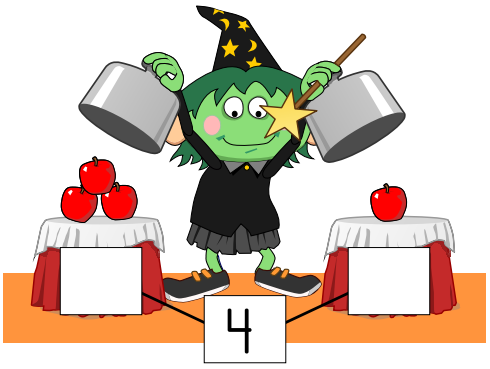

_____ + _____ = 4

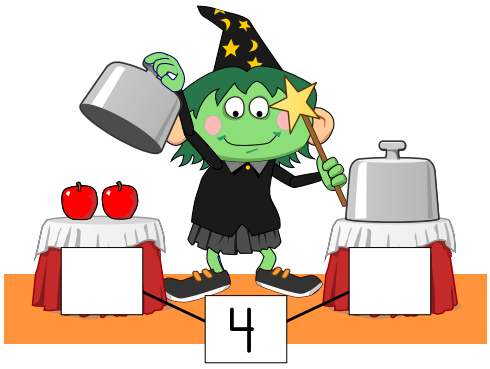

_____ + _____ = 4

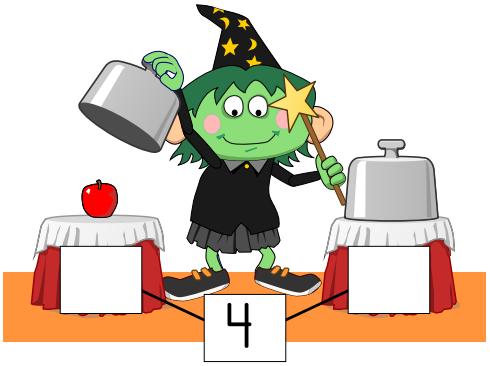

_____ + _____ = 4

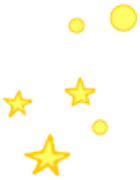

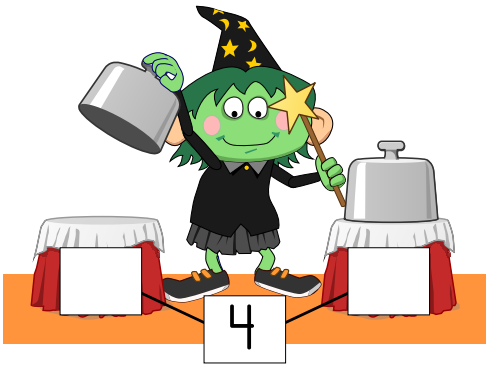

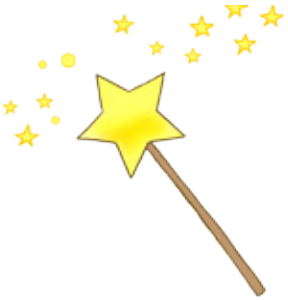

_____ + _____ = 4

©Sara Bergroth och Skolplus AB. Användande av detta upphovsrättsskyddade material kräver giltig licens för Skolplus.

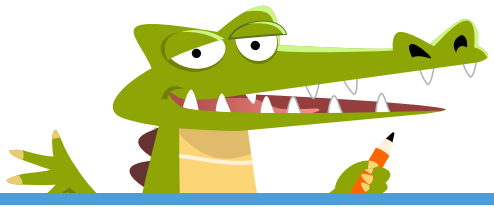

Det finns 5 svampar. Hur många ligger i korgen? Skriv additionen.

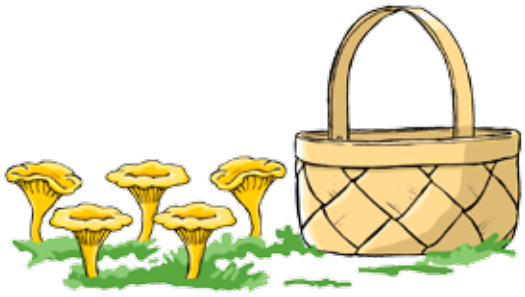

5 + _____ = 5

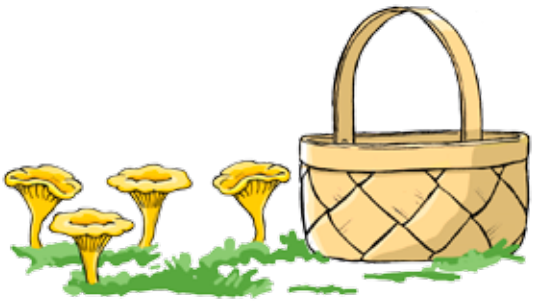

_____ + _____ = 5

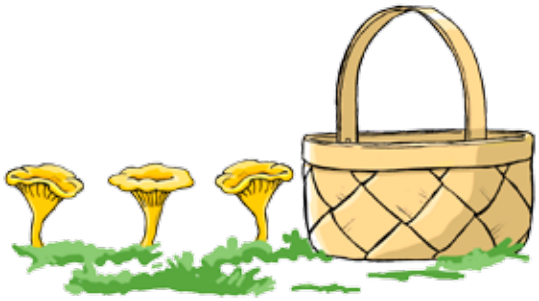

_____ + _____ = 5

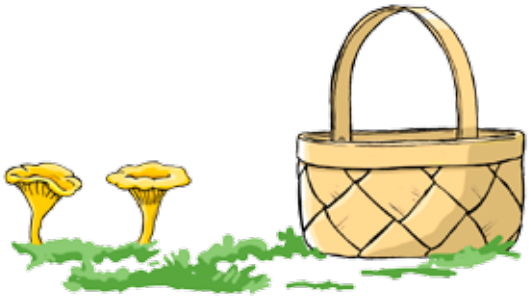

_____ + _____ = 5

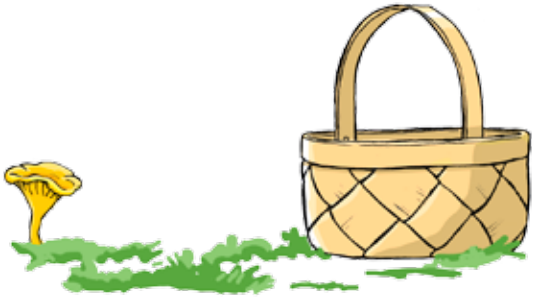

_____ + _____ = 5

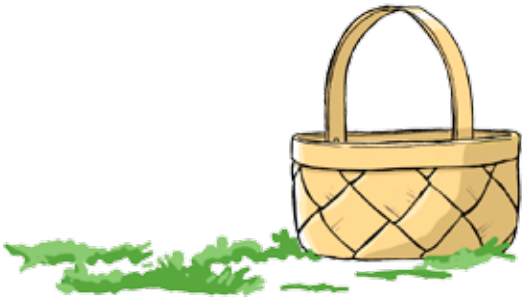

_____ + _____ = 5

©Sara Bergroth och Skolplus AB. Användande av detta upphovsrättsskyddade material kräver giltig licens för Skolplus.

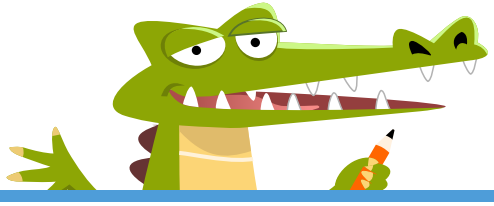

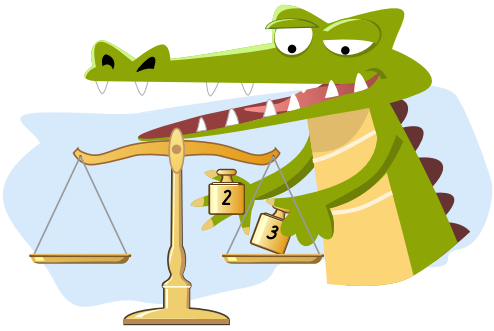

Väger det lika eller inte lika? Skriv rätt tecken i rutan.

= eller ≠

3 ☐ 3

4 ☐ 2

5 ☐ 5

1 2 ☐ 3

2 1 ☐ 4

5 ☐ 1 4

5 ☐ 2 3

©Sara Bergroth och Skolplus AB. Användande av detta upphovsrättsskyddade material kräver giltig licens för Skolplus.

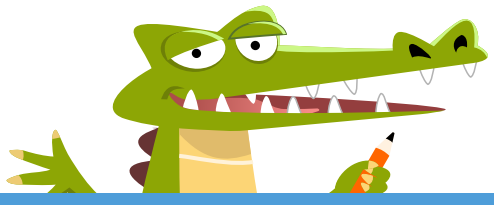

Rita fiskar så att additionen stämmer. Skriv talet som saknas.

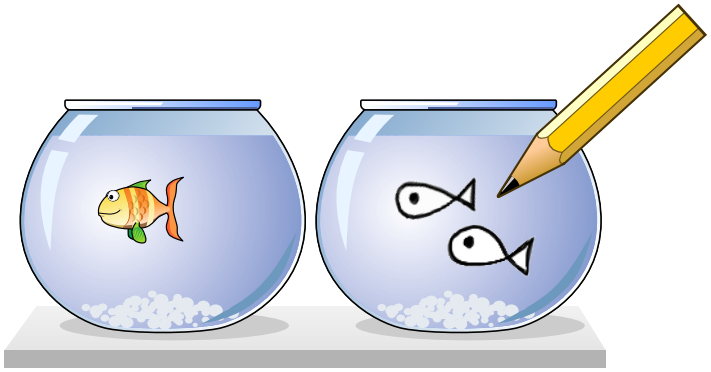

1 + 2 = 3

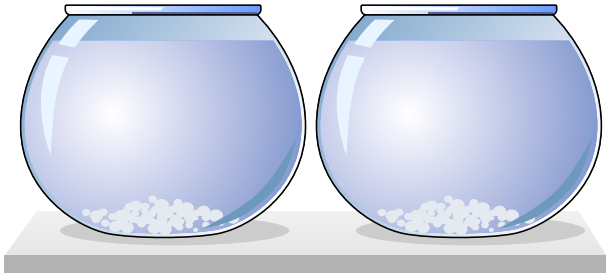

_____ + 0 = 3

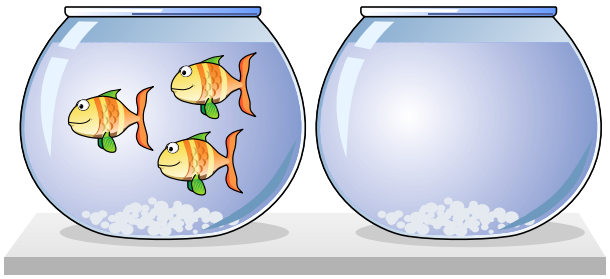

3 + _____ = 4

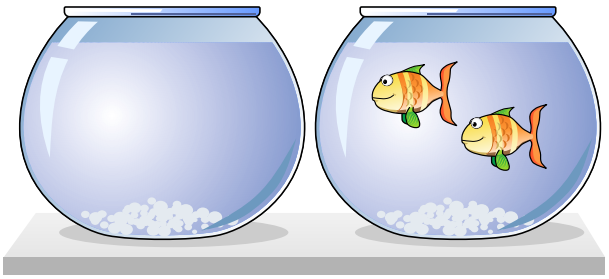

_____ + 2 = 4

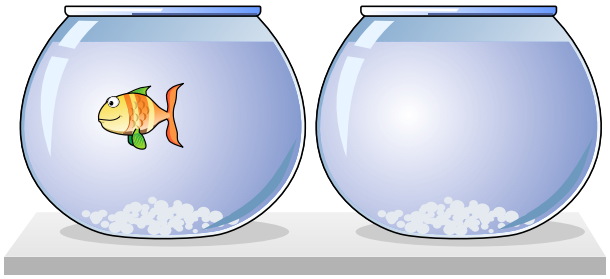

1 + _____ = 5

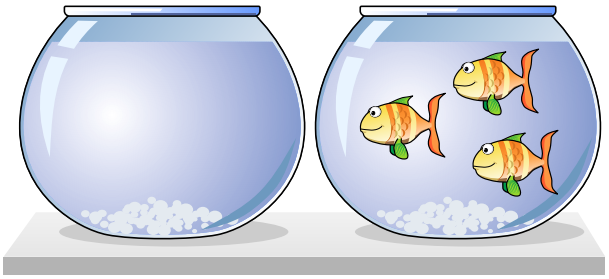

_____ + 3 = 5

©Sara Bergroth och Skolplus AB. Användande av detta upphovsrättsskyddade material kräver giltig licens för Skolplus.

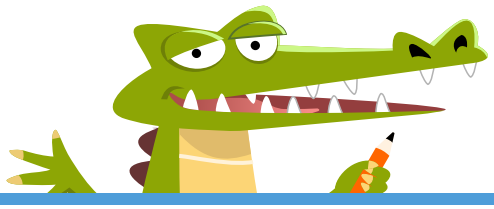

Vem får vilket fat? Dra streck.

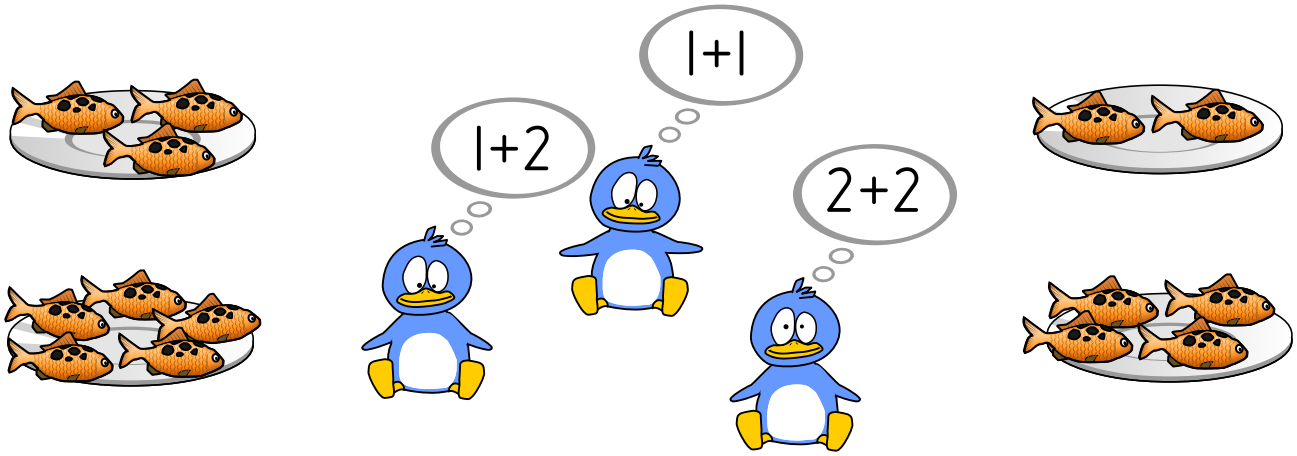

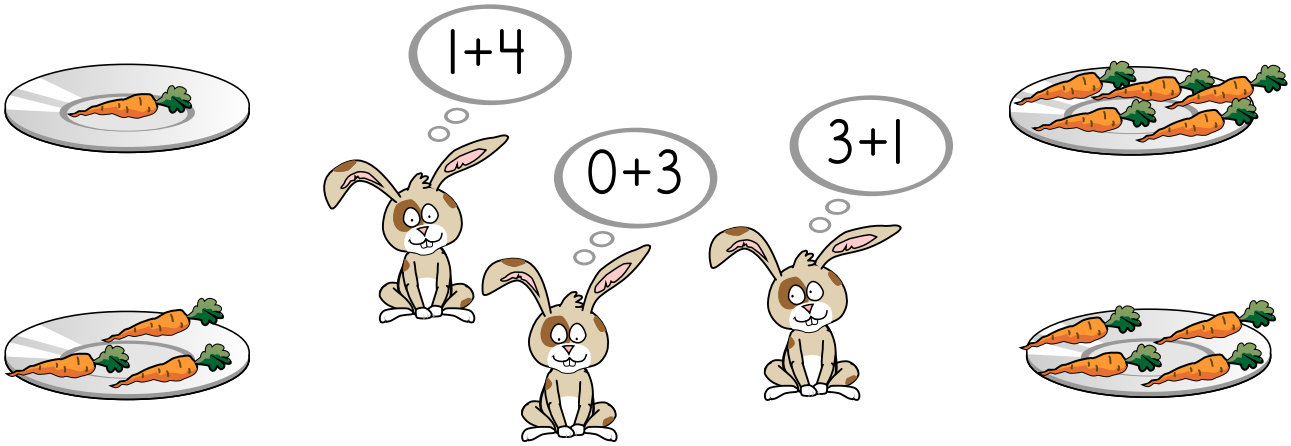

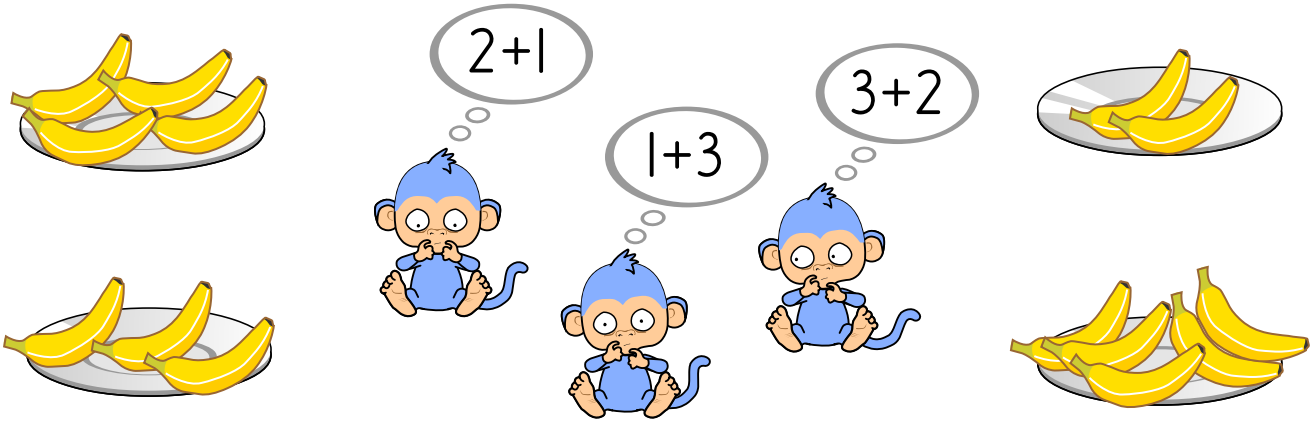

©Sara Bergroth och Skolplus AB. Användande av detta upphovsrättsskyddade material kräver giltig licens för Skolplus.

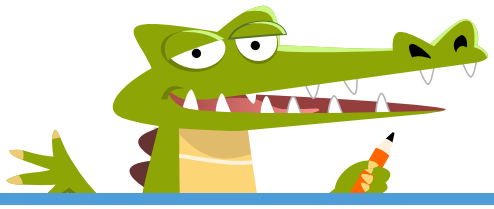

Det väger lika mycket på båda sidor. Skriv talet som saknas på vikten.

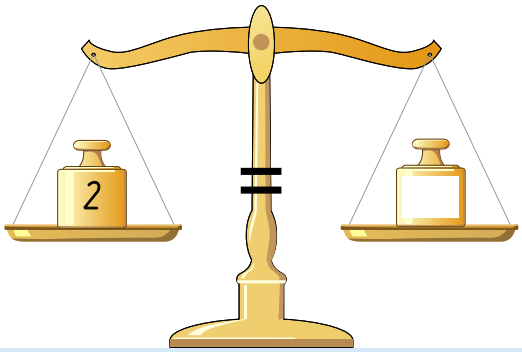

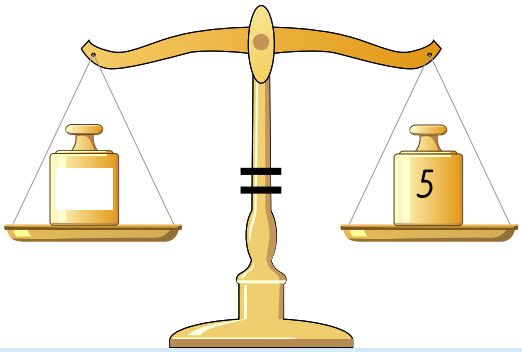

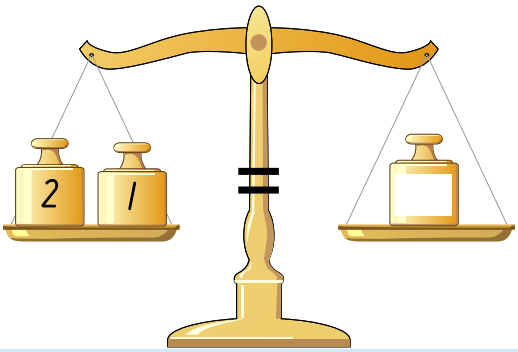

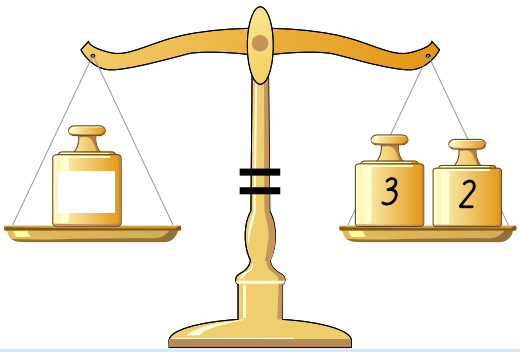

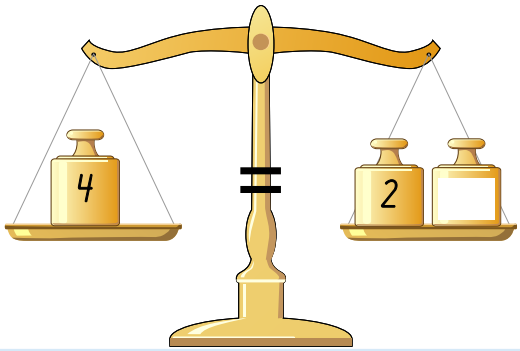

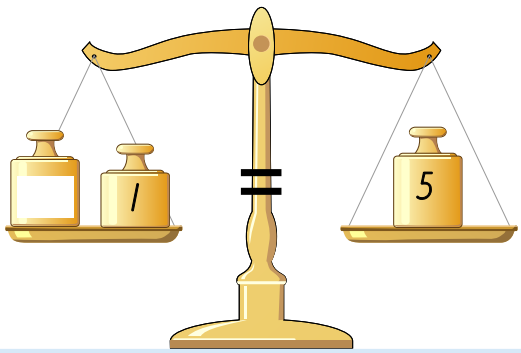

©Sara Bergroth och Skolplus AB. Användande av detta upphovsrättsskyddade material kräver giltig licens för Skolplus.

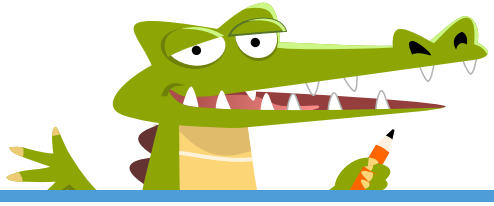

Räkna och måla.

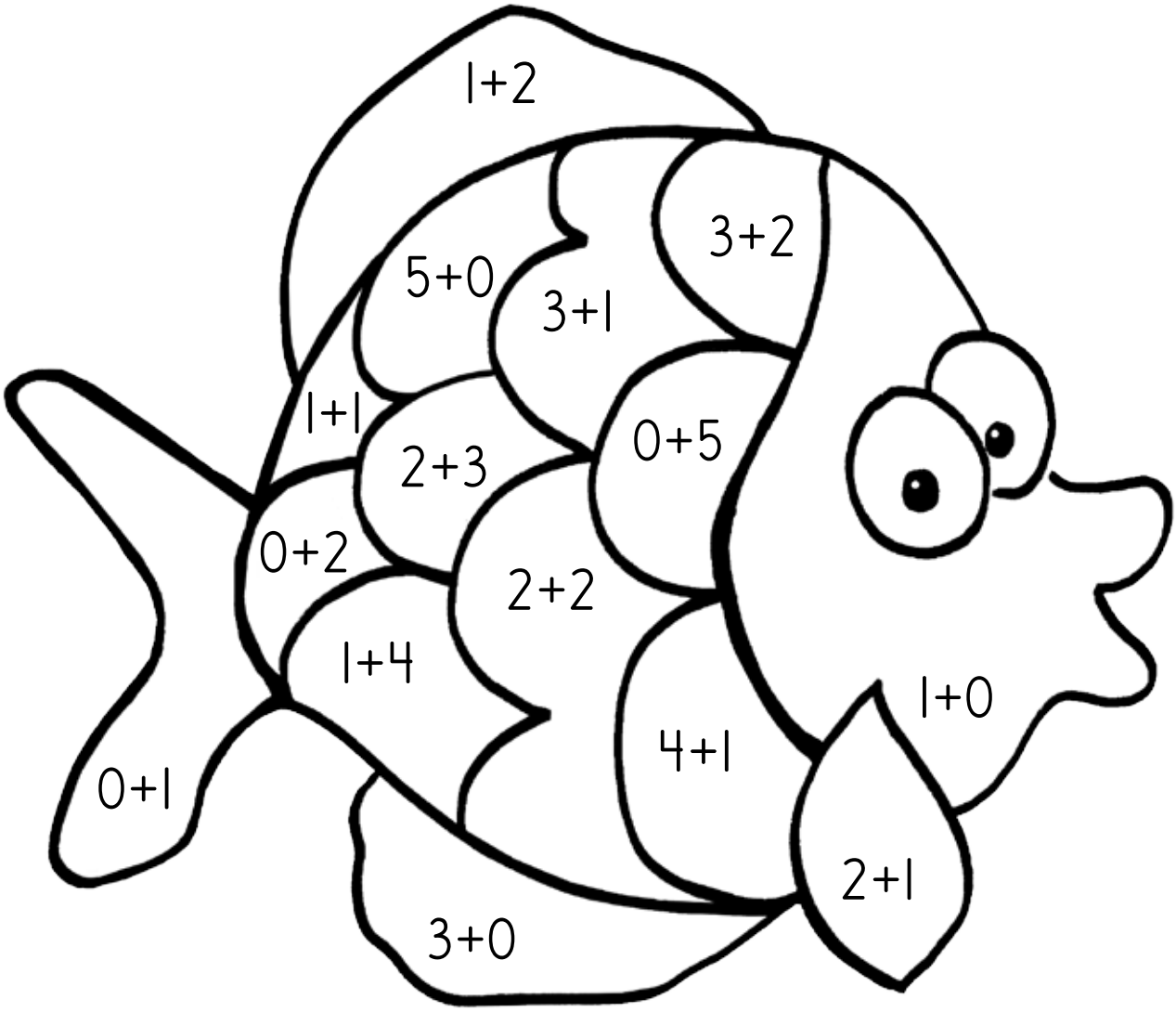

1 GUL

2 BLÅ

3 LILA

4 GRÖN

5 ORANGE

©Sara Bergroth och Skolplus AB. Användande av detta upphovsrättsskyddade material kräver giltig licens för Skolplus.