Matte+

Träna mera

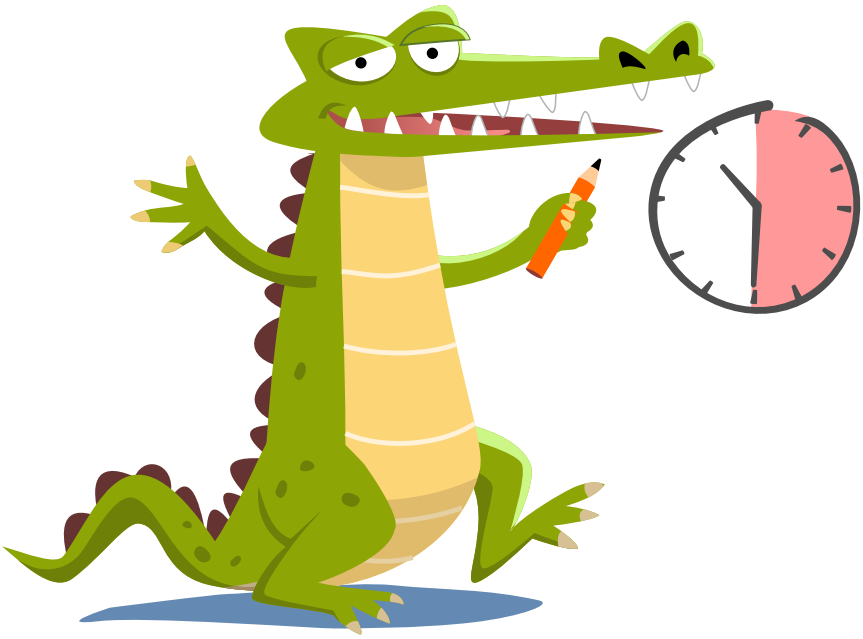

Analoga klockan

halvtimme

Namn: .....

Upphovsrätten till materialet tillhör Skolplus AB och respektive upphovsman. Materialet kan användas i den egna interna verksamheten under förutsättning att man har en licens för skolplus. Se vår webbsida skolplus.se för priser. Materialet får ej spridas vidare på till exempel internet.

Av Sara Bergroth och Skolplus AB

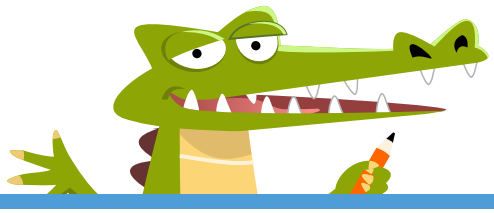

Vilka klockor visar halvtimme? Måla dem.

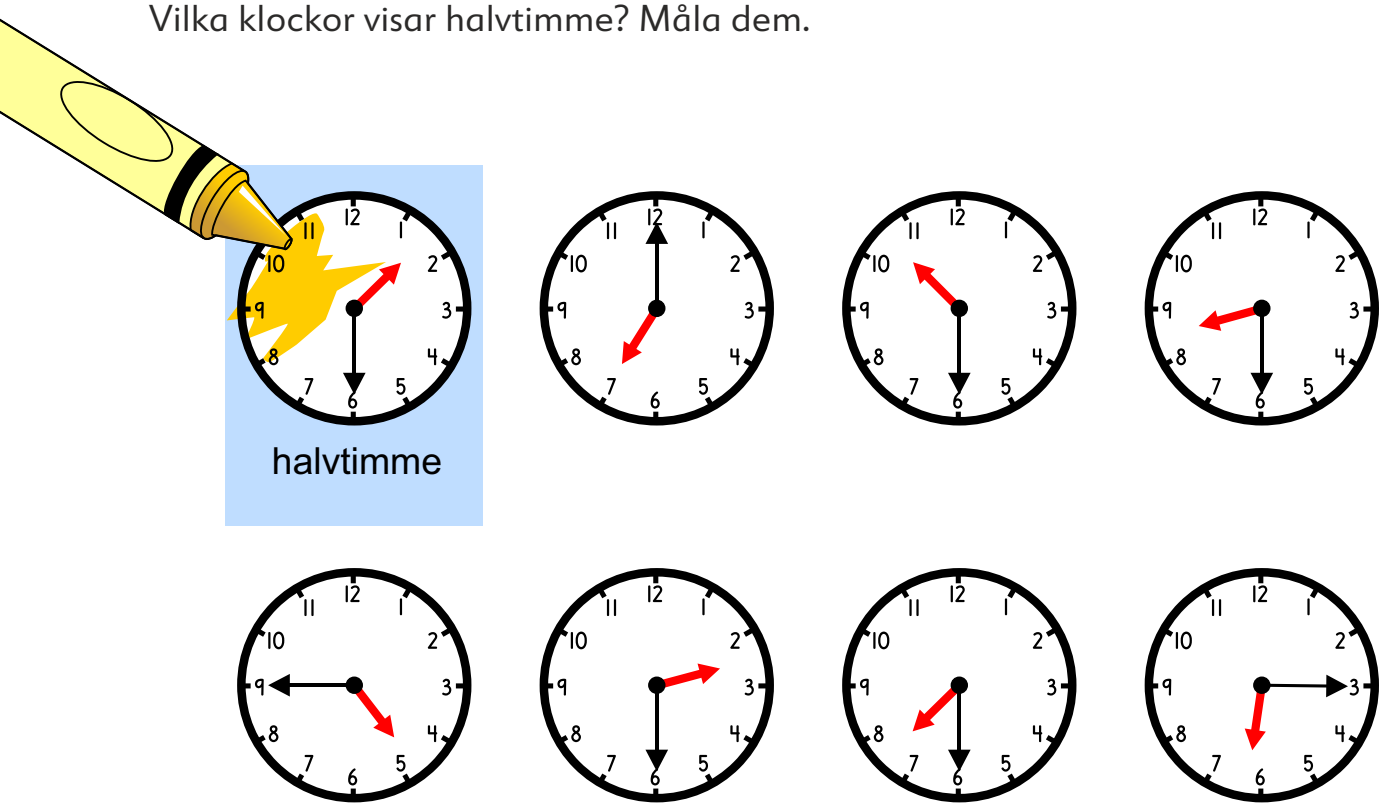

Måla den klocka och tid som hör ihop i samma färg.

halv 10

halv 2

halv 5

halv 4

halv 12

halv 7

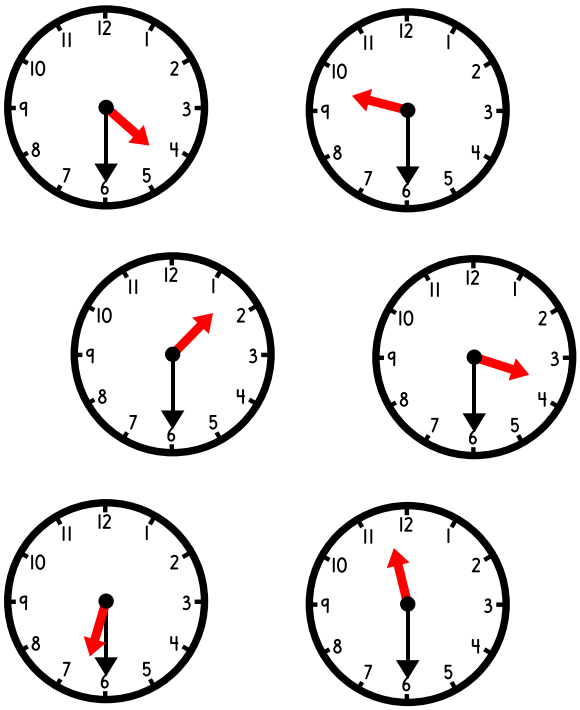

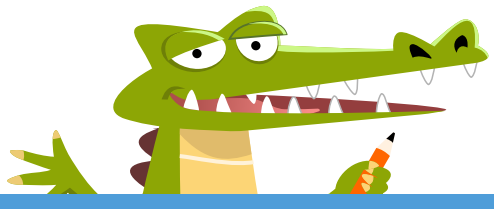

Hur mycket är klockan?

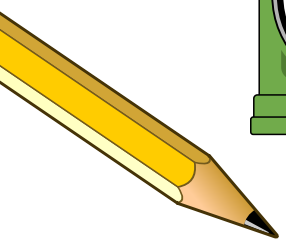

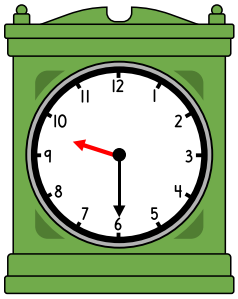

halv 10

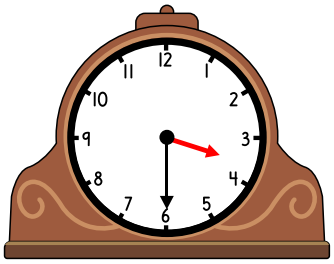

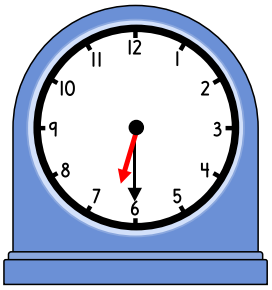

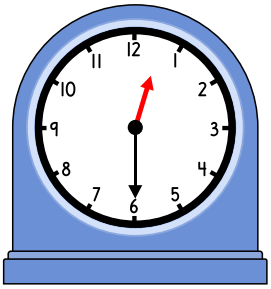

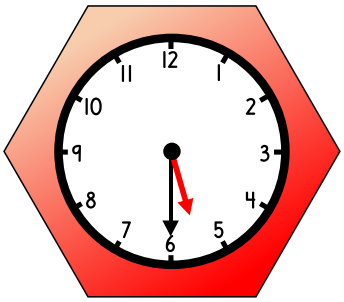

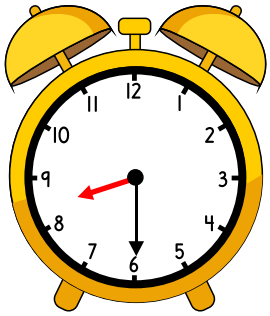

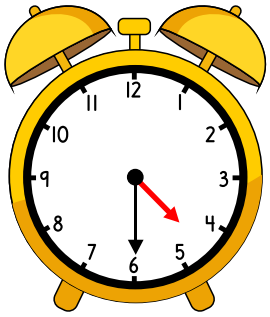

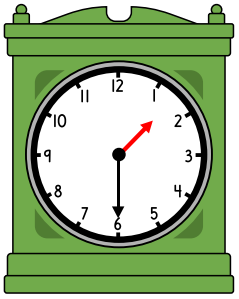

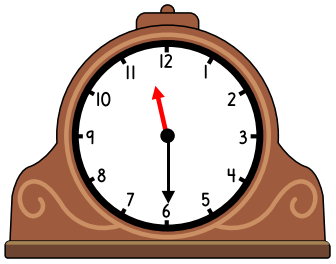

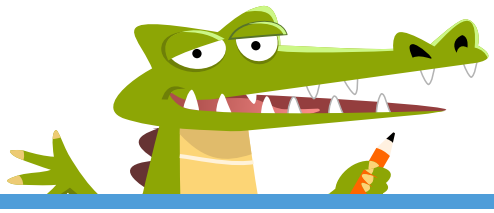

Rita timvisaren.

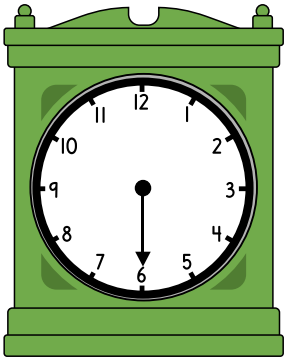

halv 2

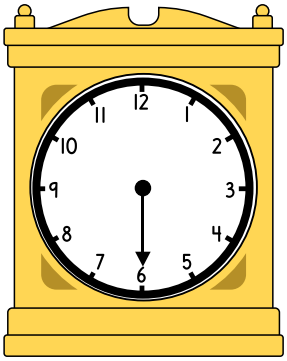

halv 11

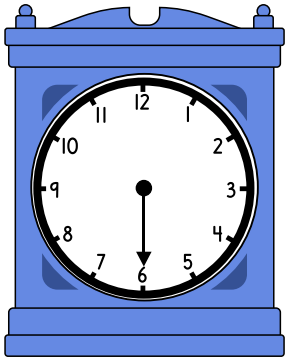

halv 6

Rita visare.

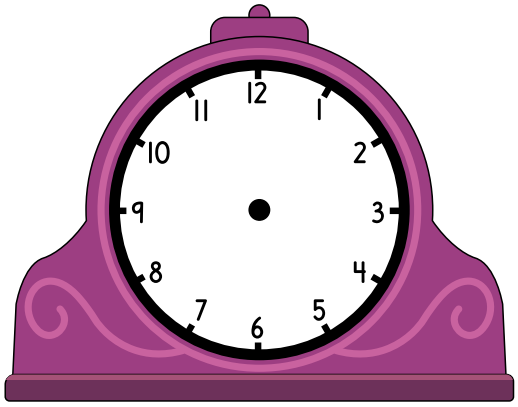

halv 5

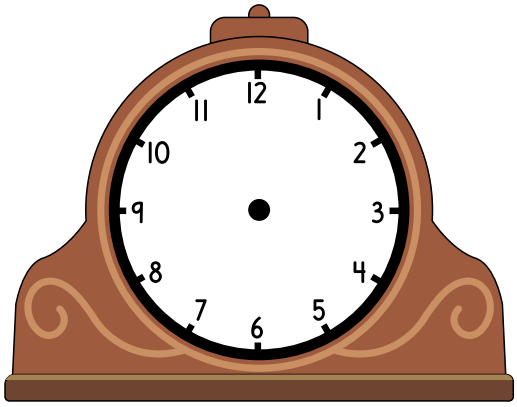

halv 10

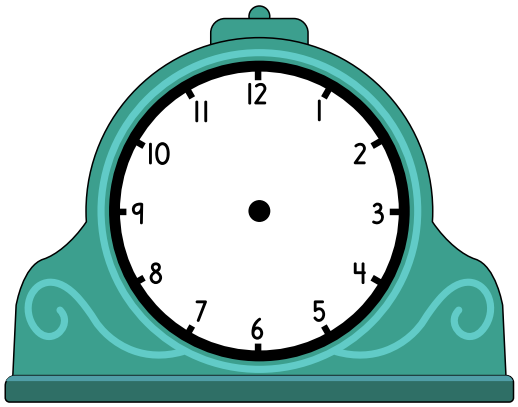

halv 8

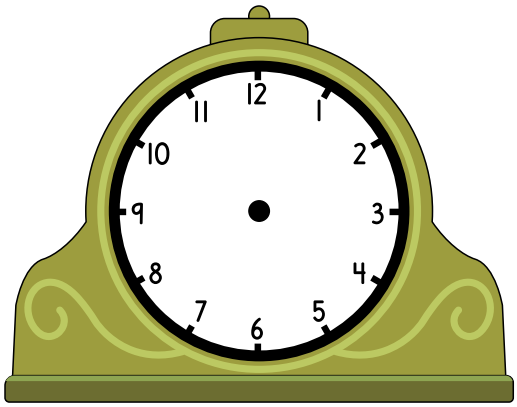

halv 1

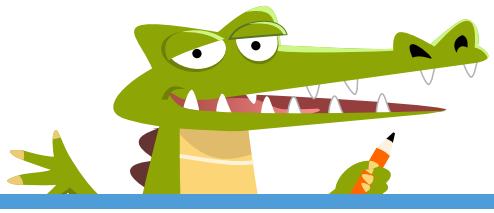

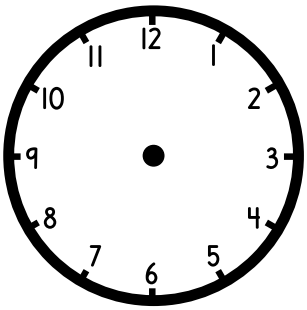

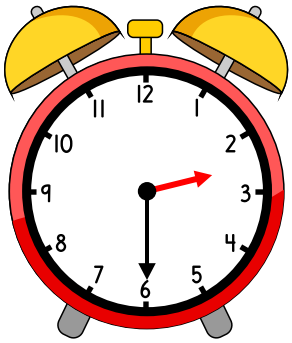

Vad var klockan för en halvtimme sedan?

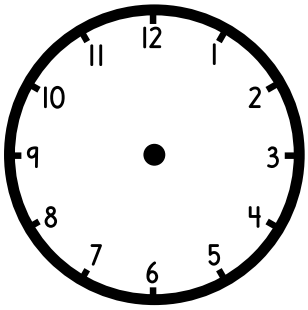

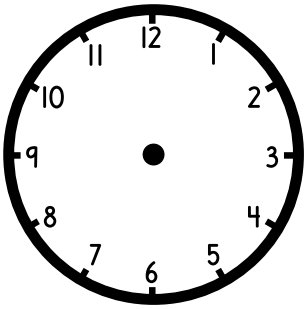

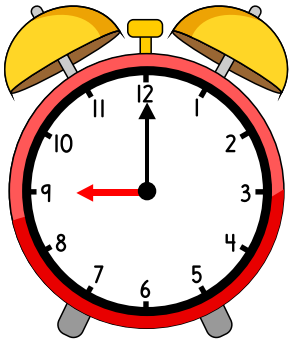

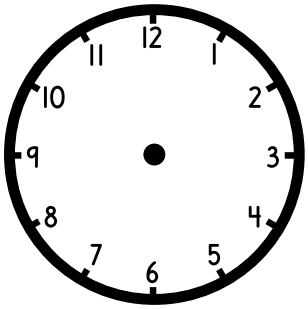

Vad är klockan om en halvtimme?

Krokodilen simmar iväg 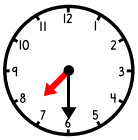 och är tillbaka 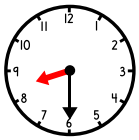

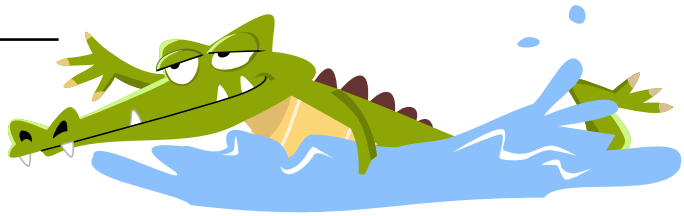

Hur lång var hans simtur? _____

Krokodilen började läsa en bok 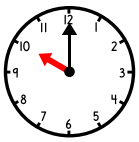 Klockan är nu 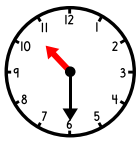

Hur länge läste han? _____

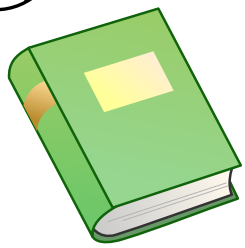

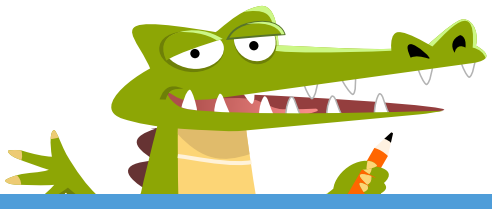

Hoppa fram en halvtimme i taget. Dra streck.

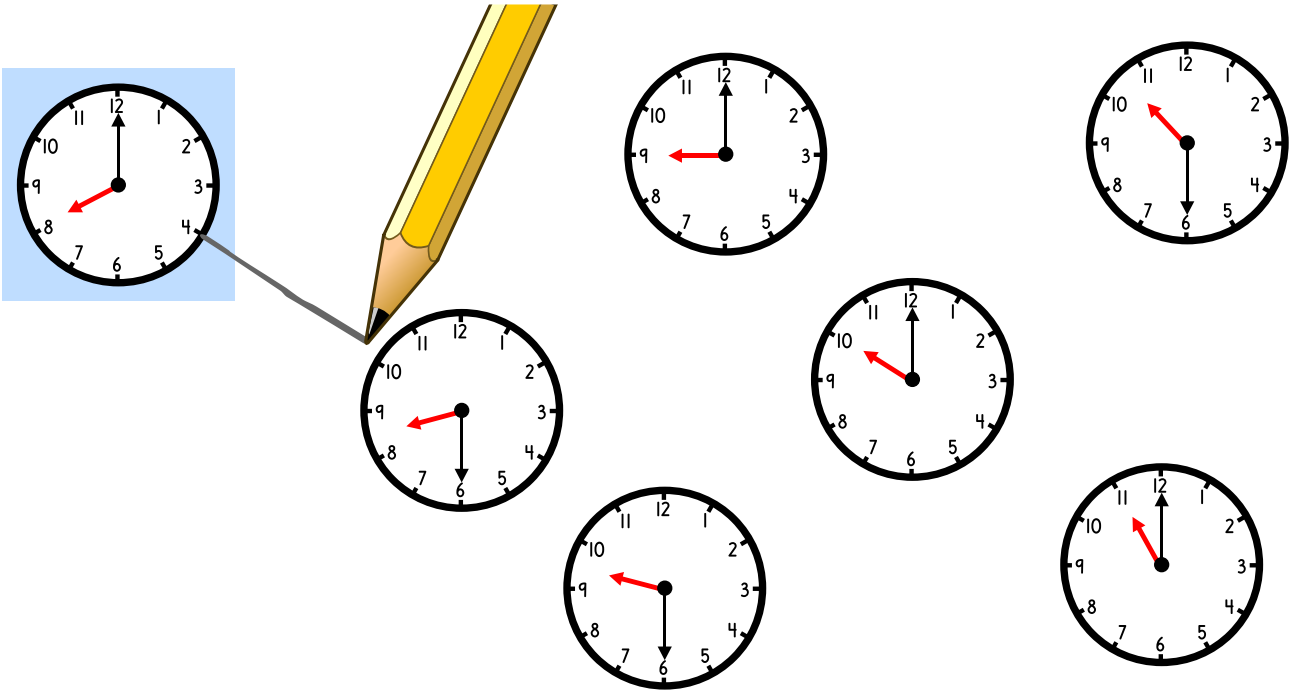

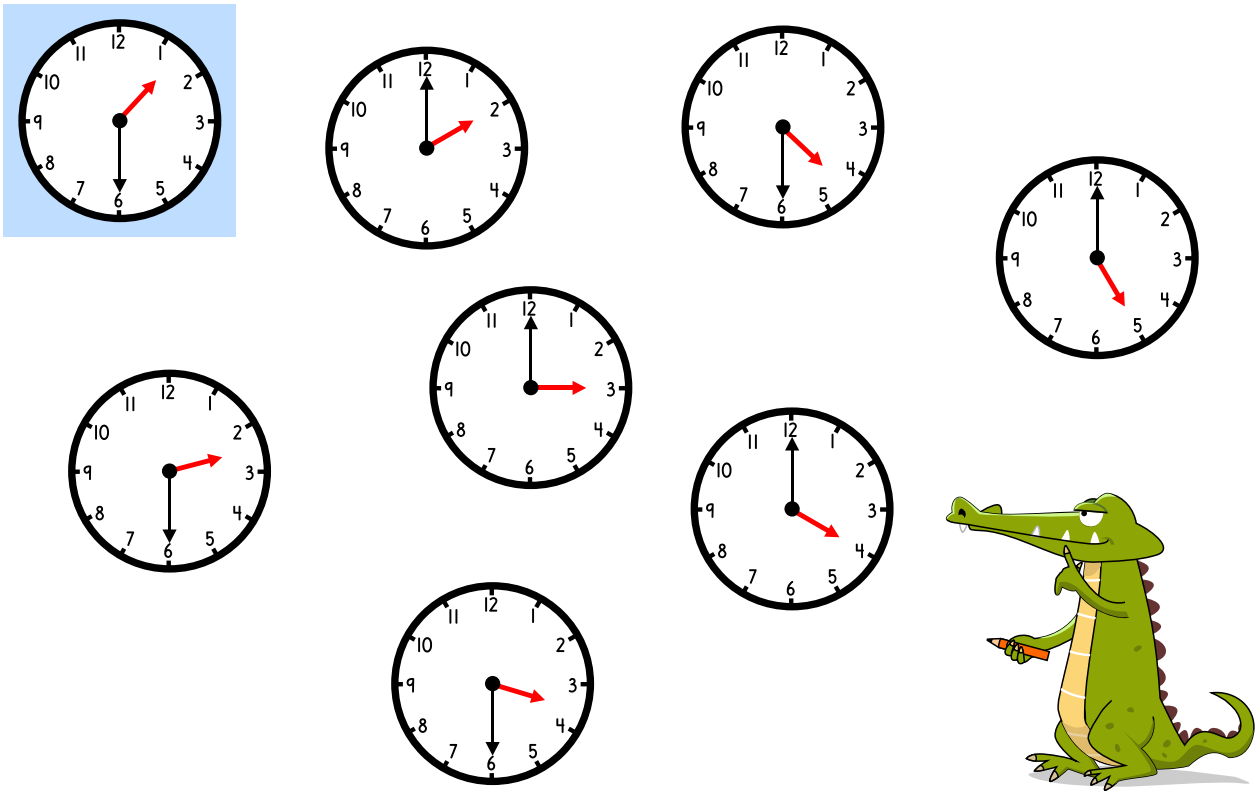