Matte+

Träna mera

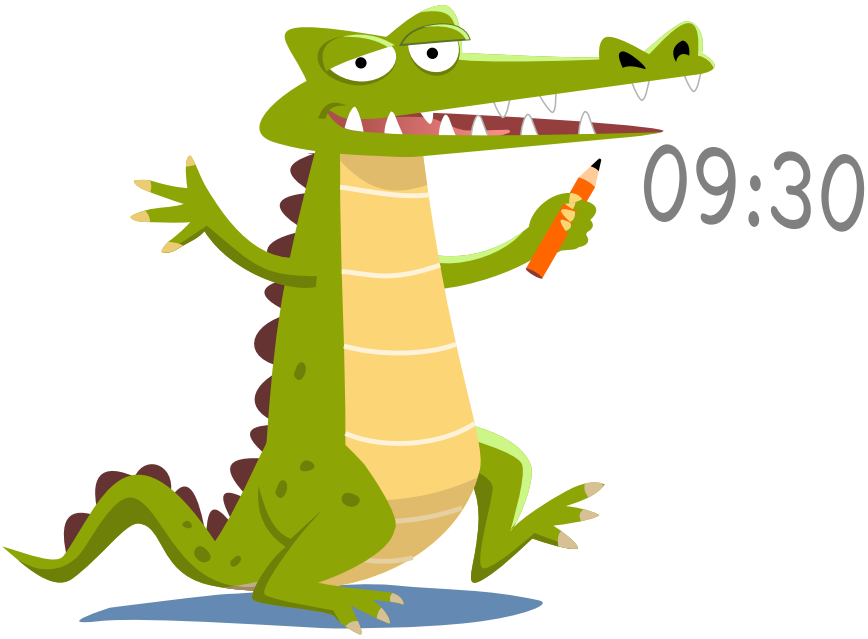

Digitala klockan

heltimme
halvtimme
kvart

Namn: .....

Upphovsrätten till materialet tillhör Skolplus AB och respektive upphovsman. Materialet kan användas i den egna interna verksamheten under förutsättning att man har en licens för skolplus. Se vår webbsida skolplus.se för priser. Materialet får ej spridas vidare på till exempel internet.

Av Sara Bergroth och Skolplus AB

Skriv dygnets alla timmar på klockan.

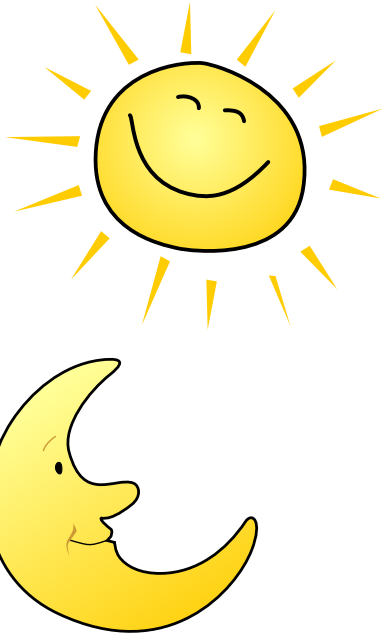

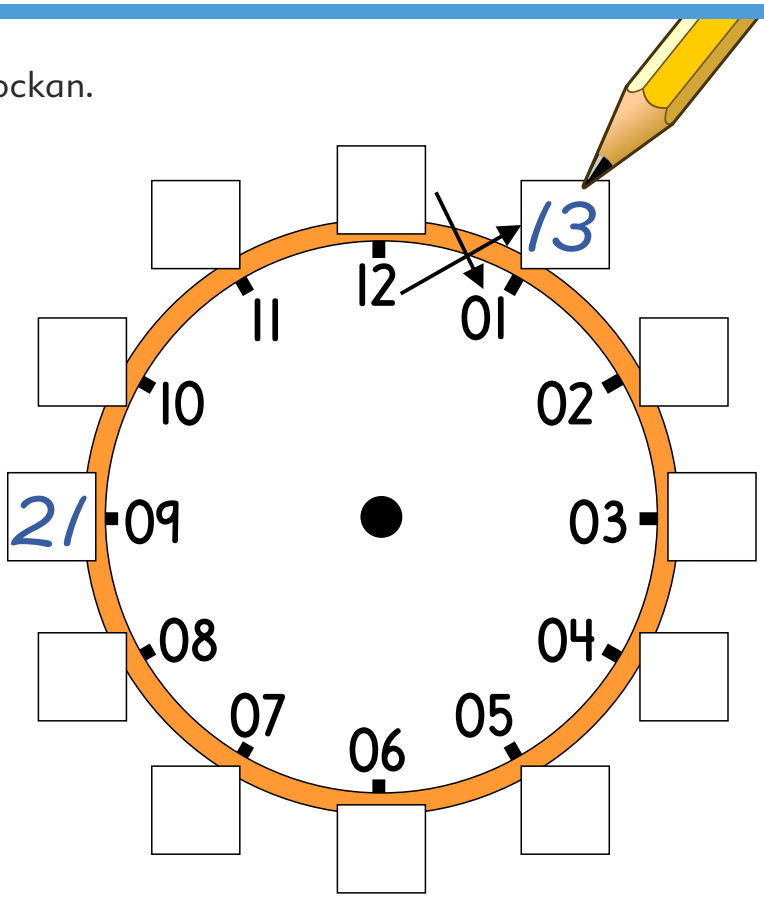

Måla de tre klockor som visar samma tid i samma färg.

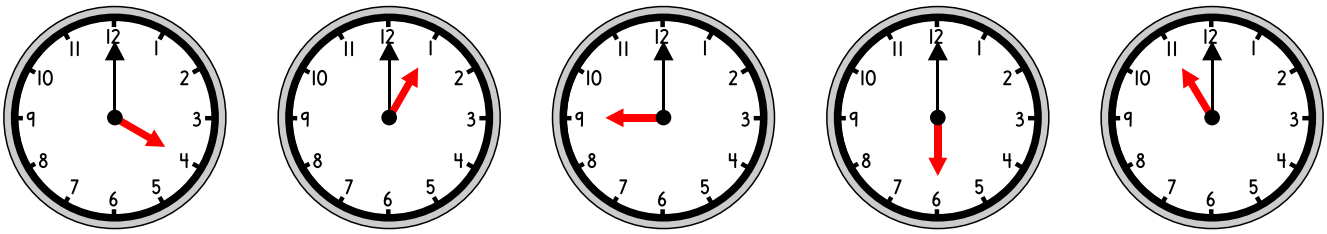

01 : 00

23 : 00

21 : 00

16 : 00

06 : 00

09 : 00

04 : 00

13 : 00

18 : 00

11 : 00

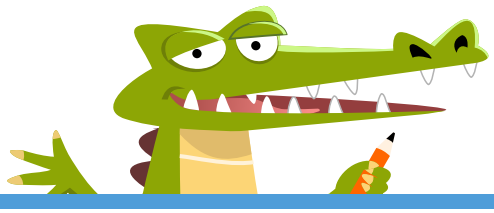

Skriv två digitala tider till varje klocka.

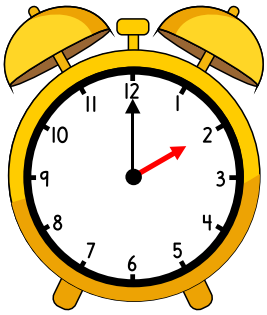
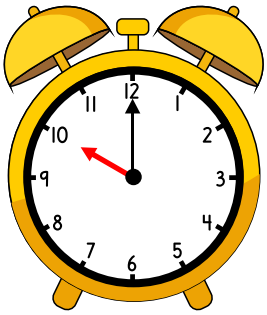
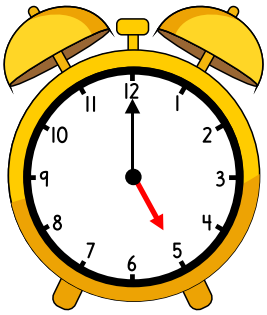
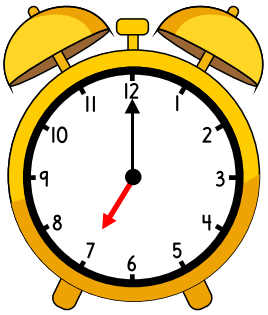

Rita visare.

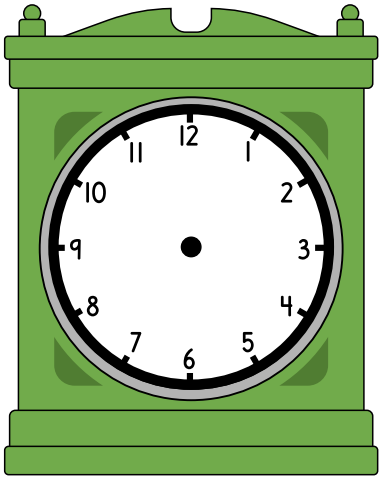
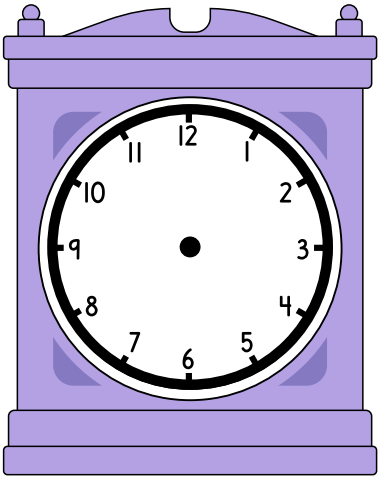
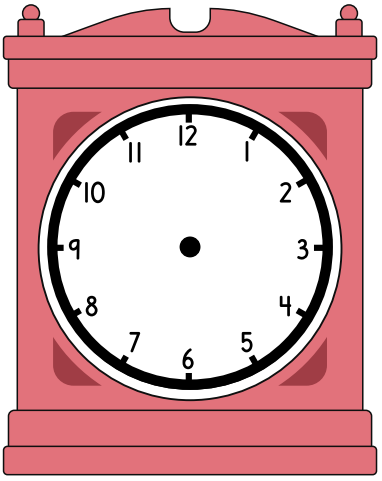

15.00 20.00 23.00

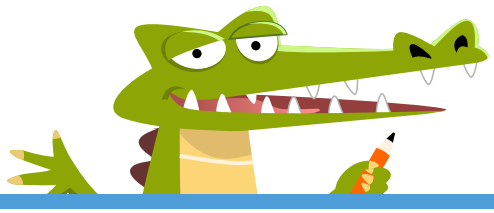

Måla de tre klockor som visar samma tid i samma färg.

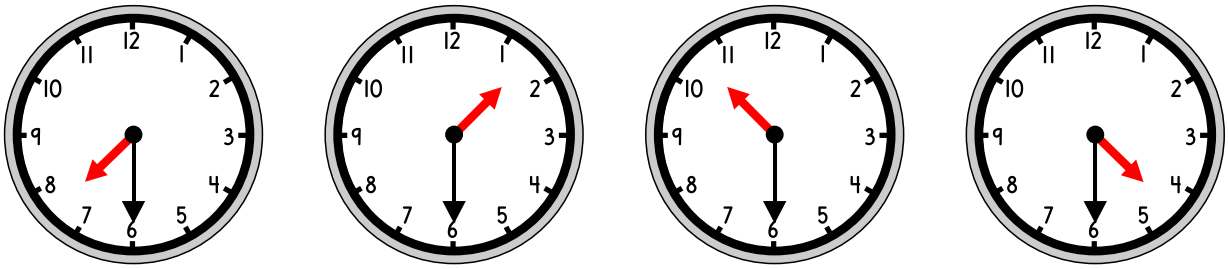

10 : 30

16 : 30

07 : 30

19 : 30

22 : 30

01 : 30

13 : 30

04 : 30

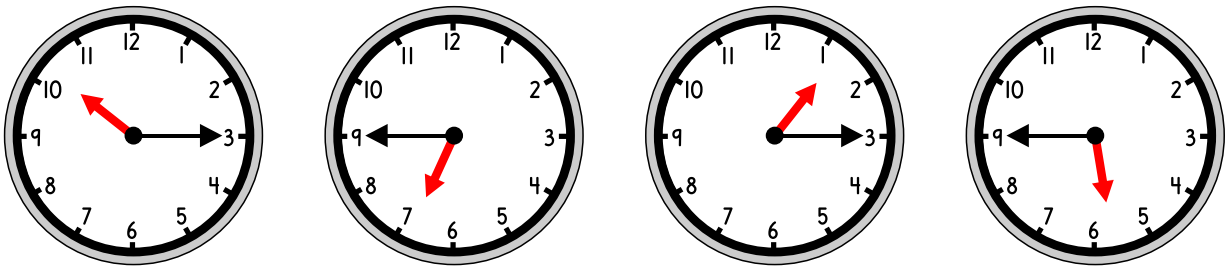

Måla de tre klockor som visar samma tid i samma färg.

05 : 45

01 : 15

17 : 45

18 : 45

06 : 45

13 : 15

10 : 15

22 : 15

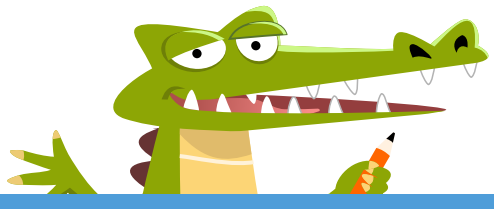

Skriv två digitala tider till varje klocka.

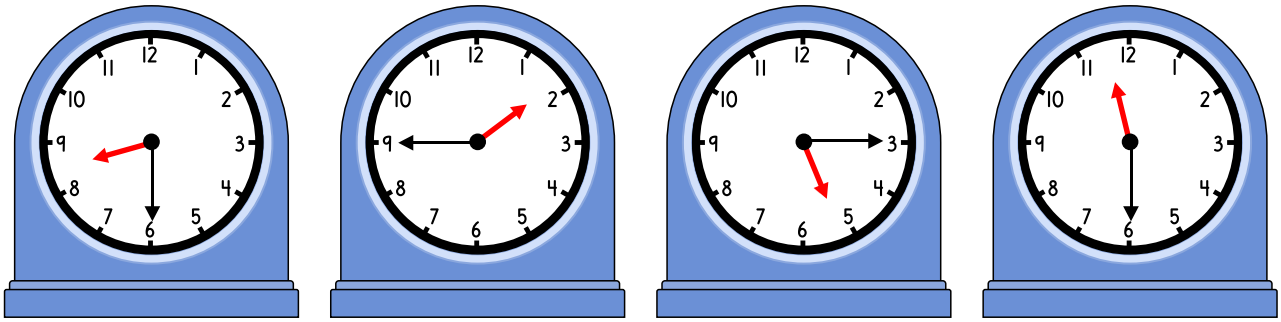

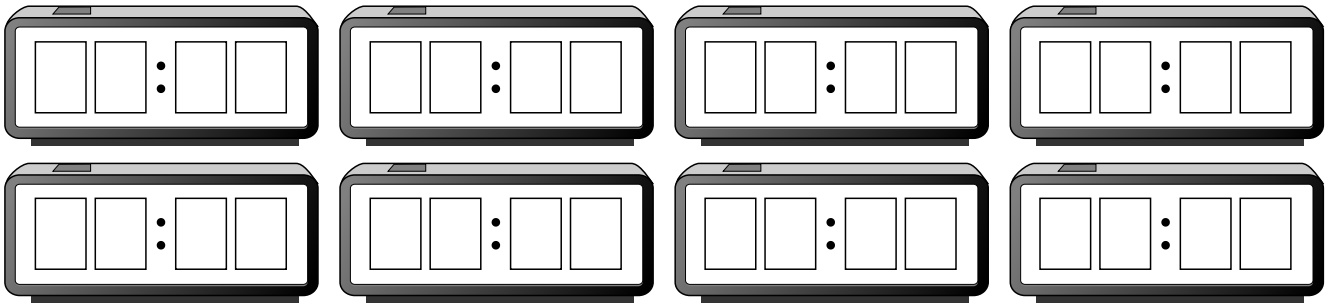

Rita visare.

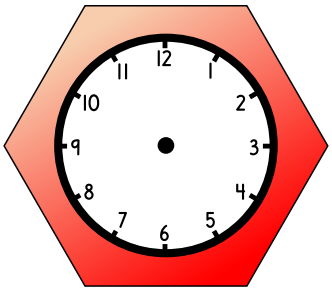

09.30

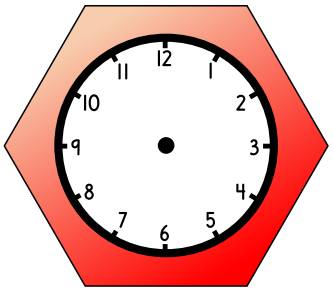

13.30

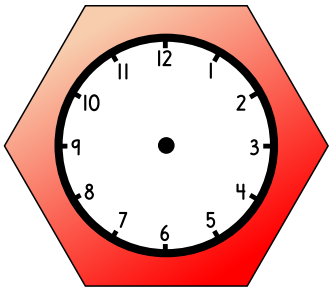

10.15

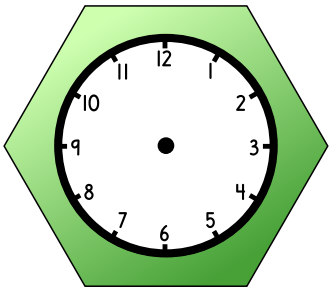

23.15

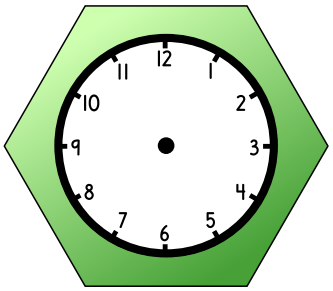

05.45

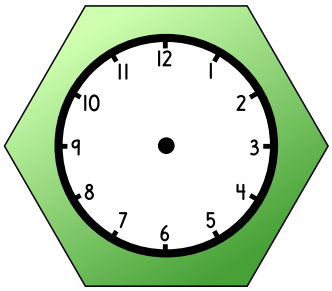

14.45

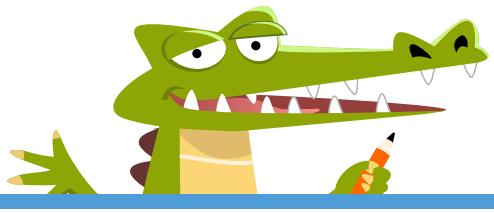

Vad är klockan...

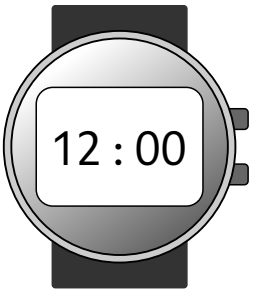

...om en halvtimme?

☐☐ : ☐☐

...om en kvart?

☐☐ : ☐☐

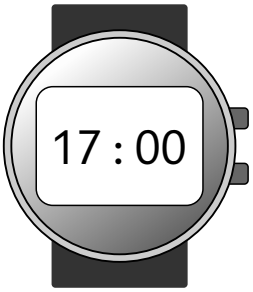

Vad var klockan...

...för en halvtimme sedan?

☐☐ : ☐☐

...för en kvart sedan?

☐☐ : ☐☐

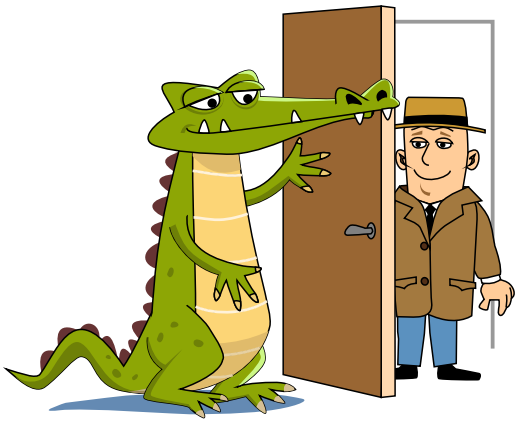

Krokodilen lägger sig för att vila 11 : 00 men måste upp

och städa 12 : 30

Hur länge har han latat sig? _____

Krokodilen fick besök 14 : 15

Klockan är nu 16 : 30

Hur länge har han haft besök?

_____